**Wie zeichnet man eigentlich ein Steuerrad? Step-By-Step-Anleitung**

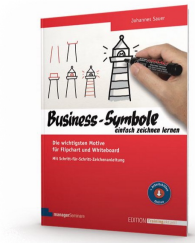


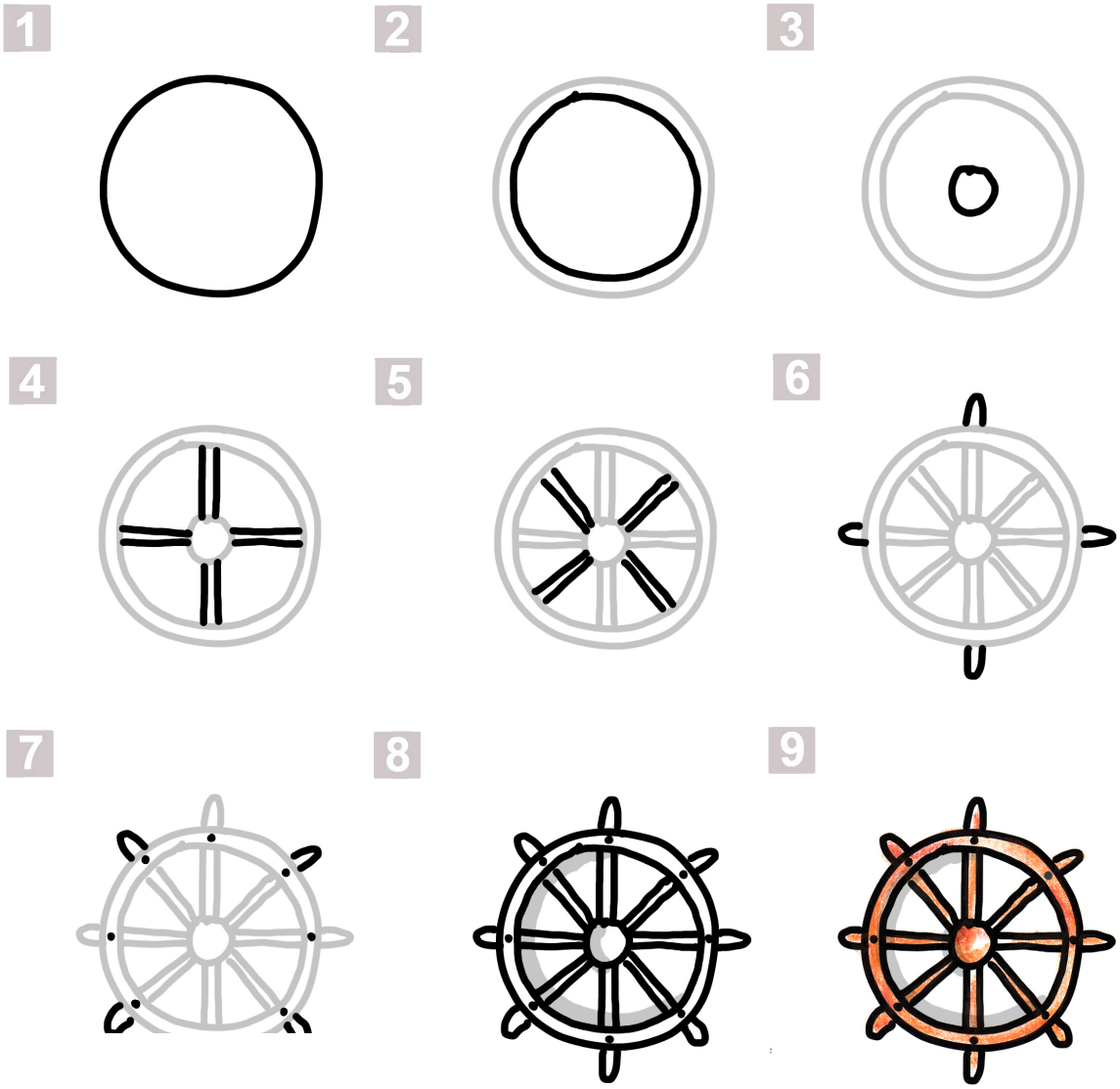


**Weitere Beispielvarianten...**

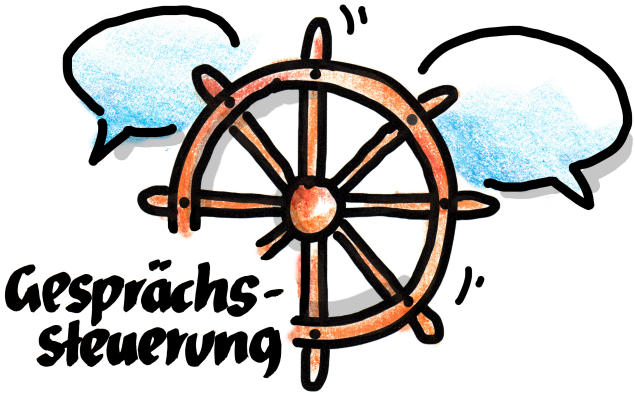


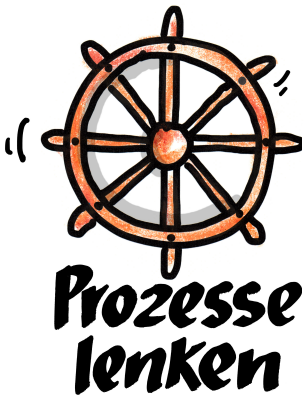


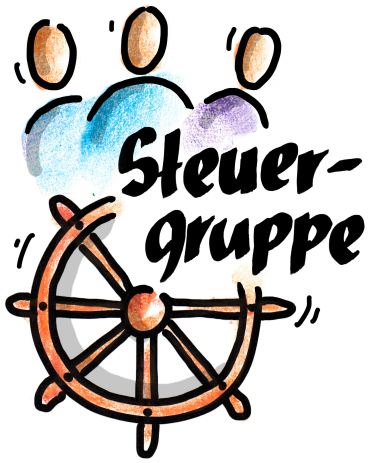


www.flipchart-coach.de